**Coodanup CC**

# Workcard

**Number**

**M44w5**

**Level:**

**Strand:** **Measurement** **Substrand:** **Indirect measurement**

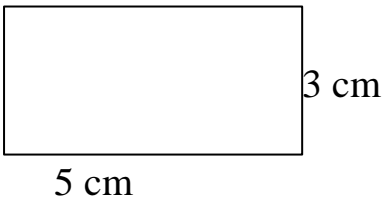

Here is how to set out an area of a rectangle question.

Length = 5cm
Width = 3cm

Area of Rectangle = Length x Width
= 5cm x 3cm
= 15cm²

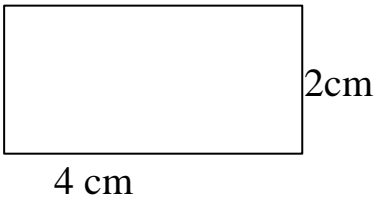

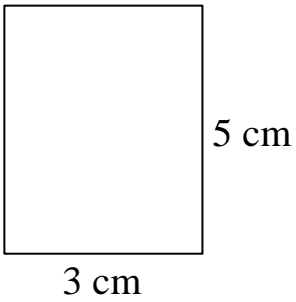

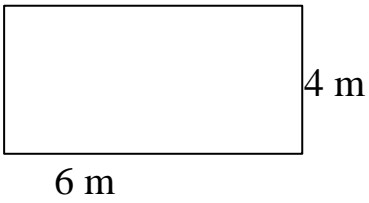

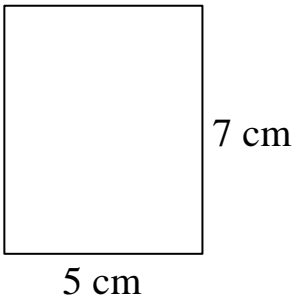

Use the above working out to calculate the area of these rectangles.

Now draw 5 rectangles of your own and calculate their areas

Reflection